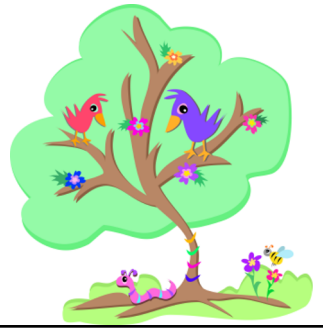

There were 17 birds in a tree. 8 flew away. How many birds are left?

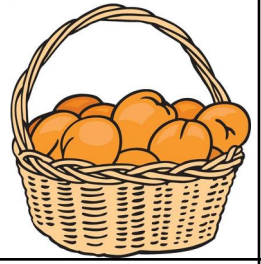

There are 18 oranges in a basket. The children eat 9 of the oranges. How many oranges are left in the basket?

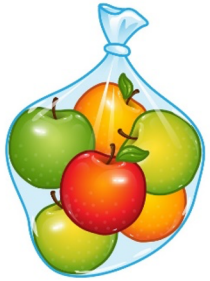

There are 20 apples in a bag. 7 of these apples were eaten. How many apples are left?

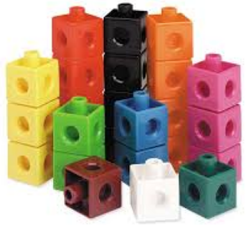

Ms. C has 18 cubes. She gives away 9 to the children. How many cubes are left?

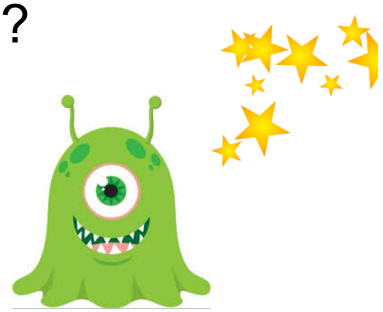

There are 17 stars in space. A naughty alien zapped 9. How many stars are left?

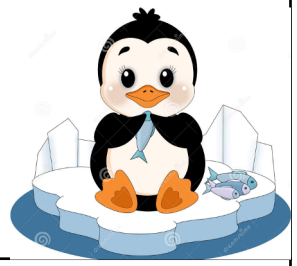

A happy penguin collects 13 fish from the lake. He felt hungry and ate 5. How many fish are left?

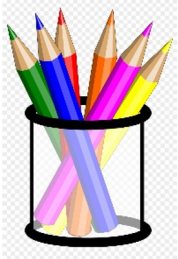

Magda has 20 colouring pencils. She gives Tom 9 pencils to use for his picture. How many pencils does Magda have now?

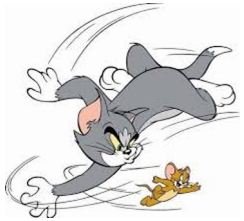

Toby the fat cat catches 12 mice. But 6 of them escape. How many mice are left?

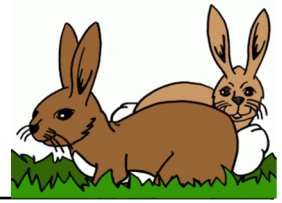

There are 15 rabbits in a field. 6 of them hop off. How many rabbits are left?

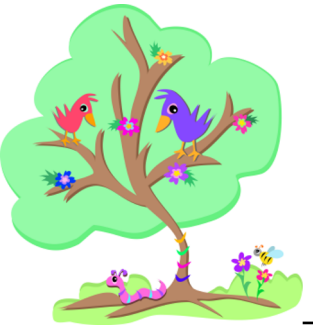

There were 7 birds in a tree. 3 flew away. How many birds are left?

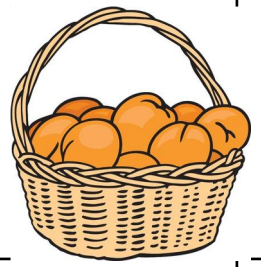

There are 8 oranges in a basket. The children eat 5 of the oranges. How many oranges are left in the basket?

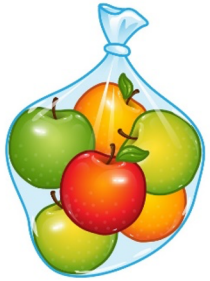

There are 10 apples in a bag. 4 of these apples were eaten. How many apples are left?

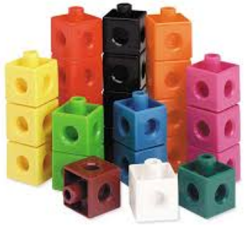

Ms. C has 9 cubes. She gives away 3 to the children. How many cubes are left?

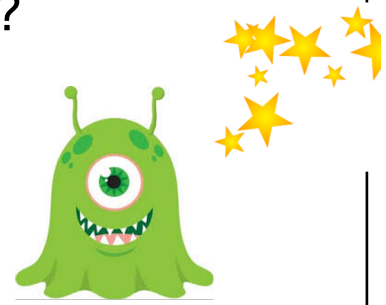

There are 7 stars in space. A naughty alien zapped 4. How many stars are left?

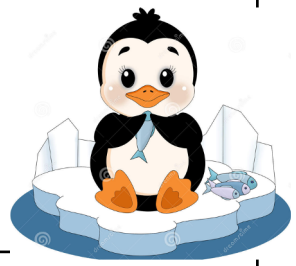

A happy penguin collects 8 fish from the lake. He felt hungry and ate 6. How many fish are left?

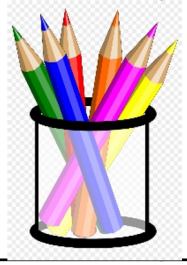

Magda has 10 colouring pencils. She gives Tom 7 pencils to use for his picture. How many pencils does Magda have now?

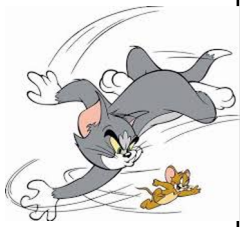

Toby the fat cat catches 9 mice. But 6 of them escape. How many mice are left?

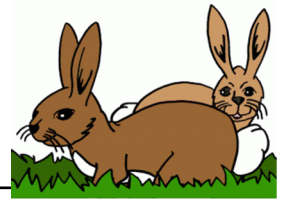

There are 10 rabbits in a field. 2 of them hop off. How many rabbits are left?